星 創 香 港 兒 童 文 化 協 會

Starla Children Arts & Culture Association

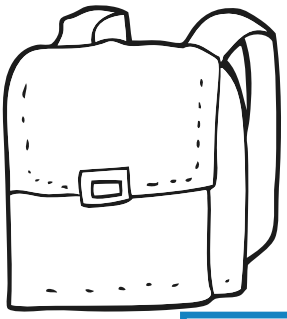

Complete the equation shown on the hands and write the answer in the space provided.

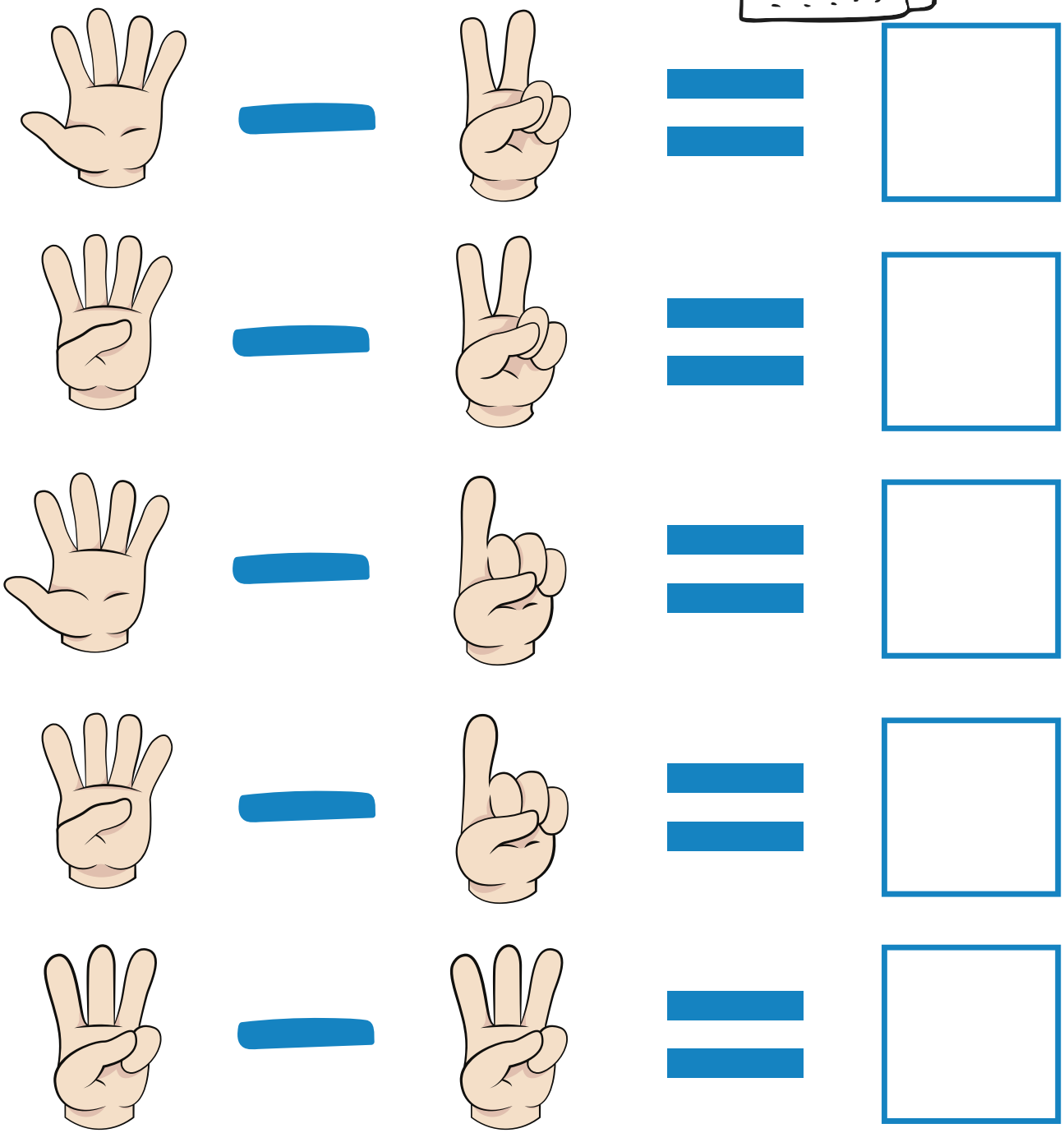

星 創 香 港 兒 童 文 化 協 會

Starla Children Arts & Culture Association

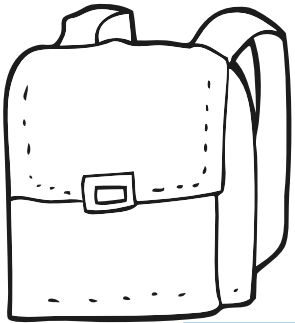

Complete the equation shown on the hands and write the answer in the space provided.

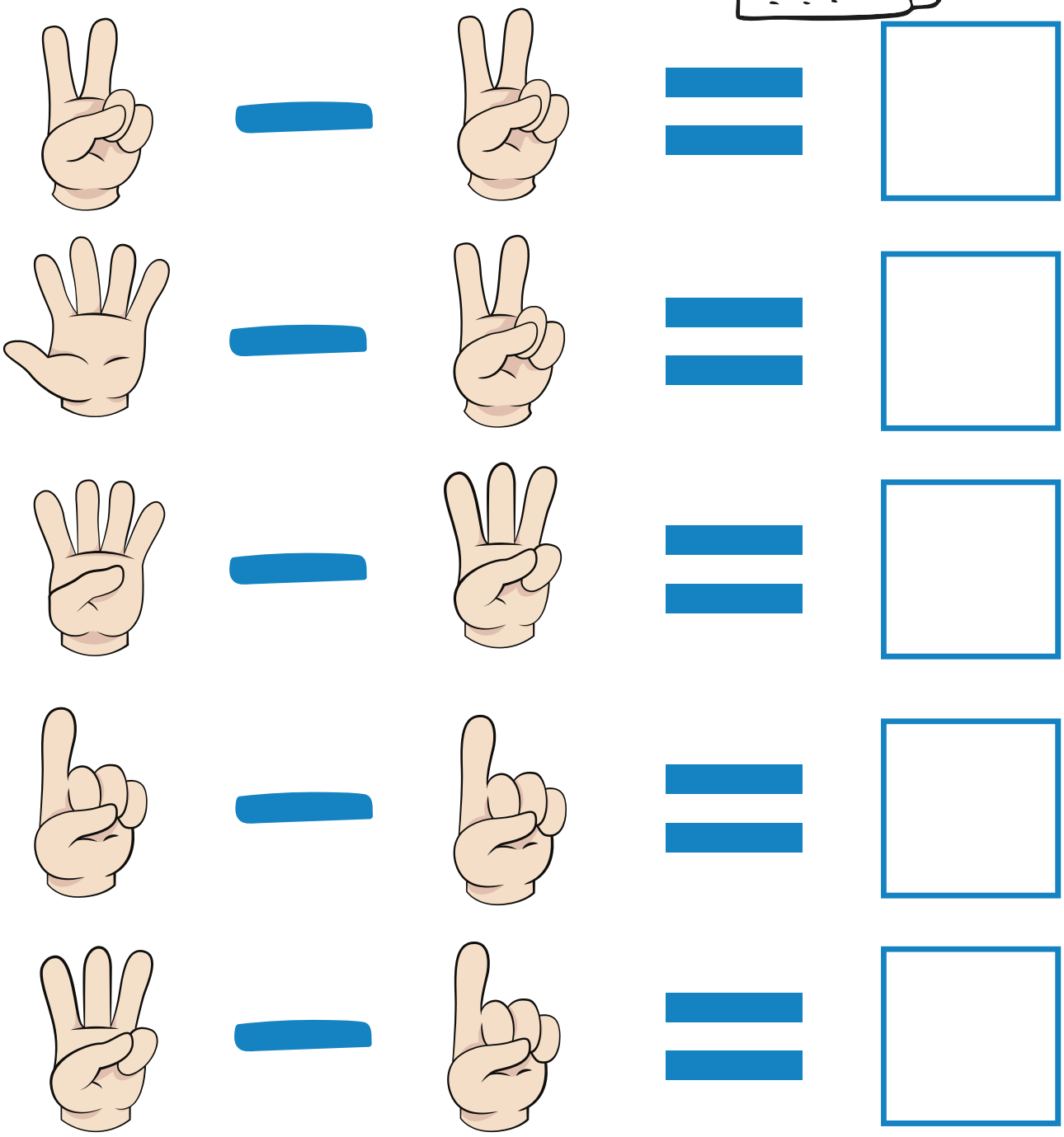

星 創 香 港 兒 童 文 化 協 會

Starla Children Arts & Culture Association

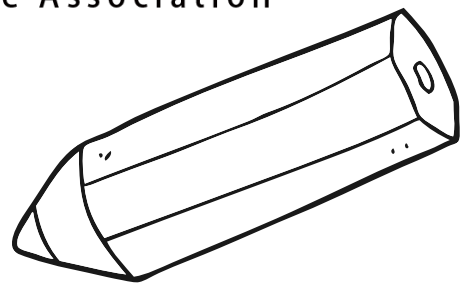

Complete the equation shown on the hands and write the answer in the space provided.

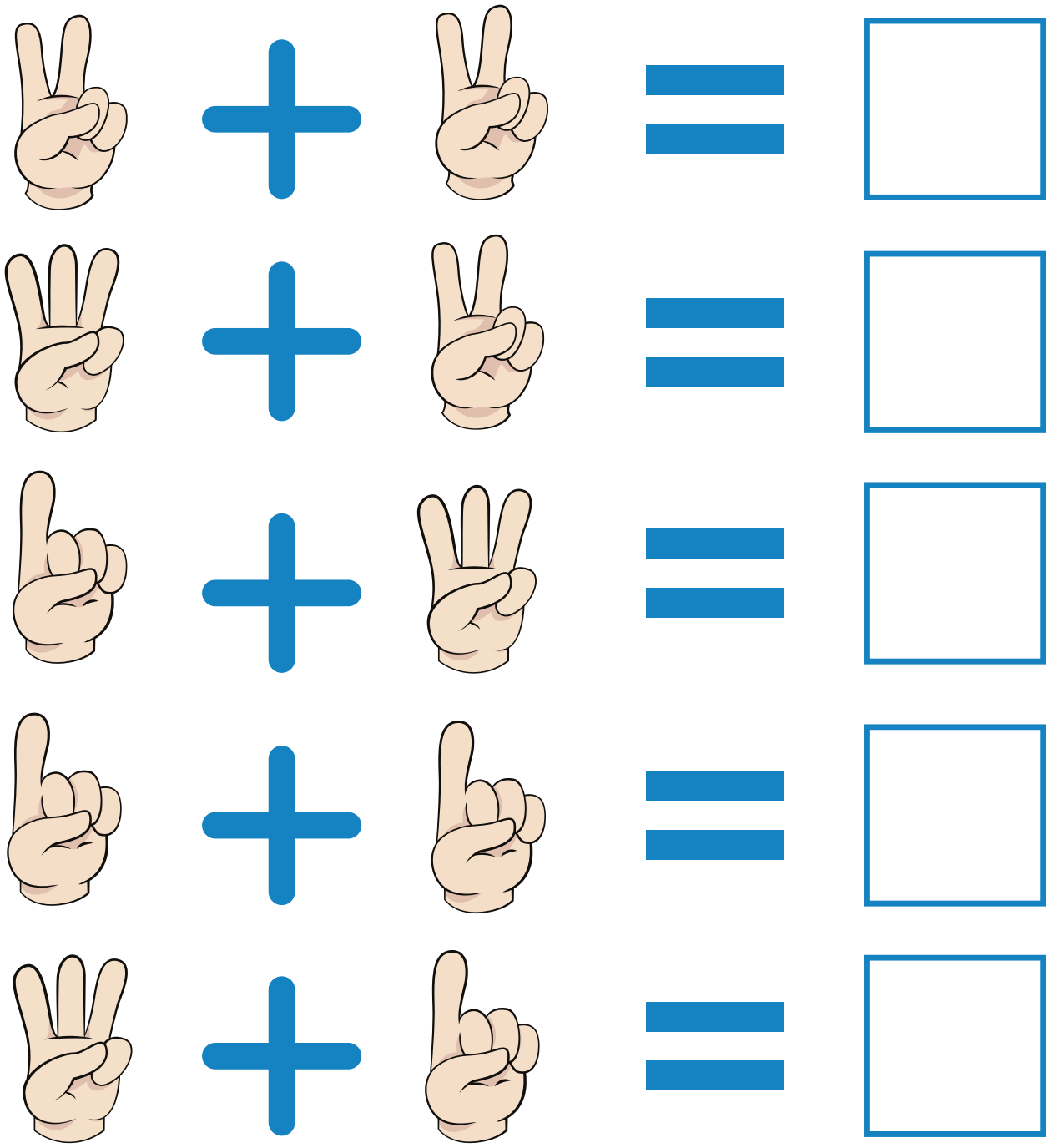

星 創 香 港 兒 童 文 化 協 會

Starla Children Arts & Culture Association

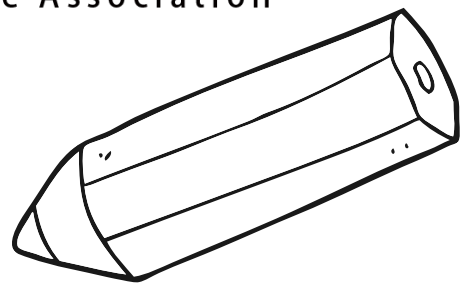

Complete the equation shown on the hands and write the answer in the space provided.

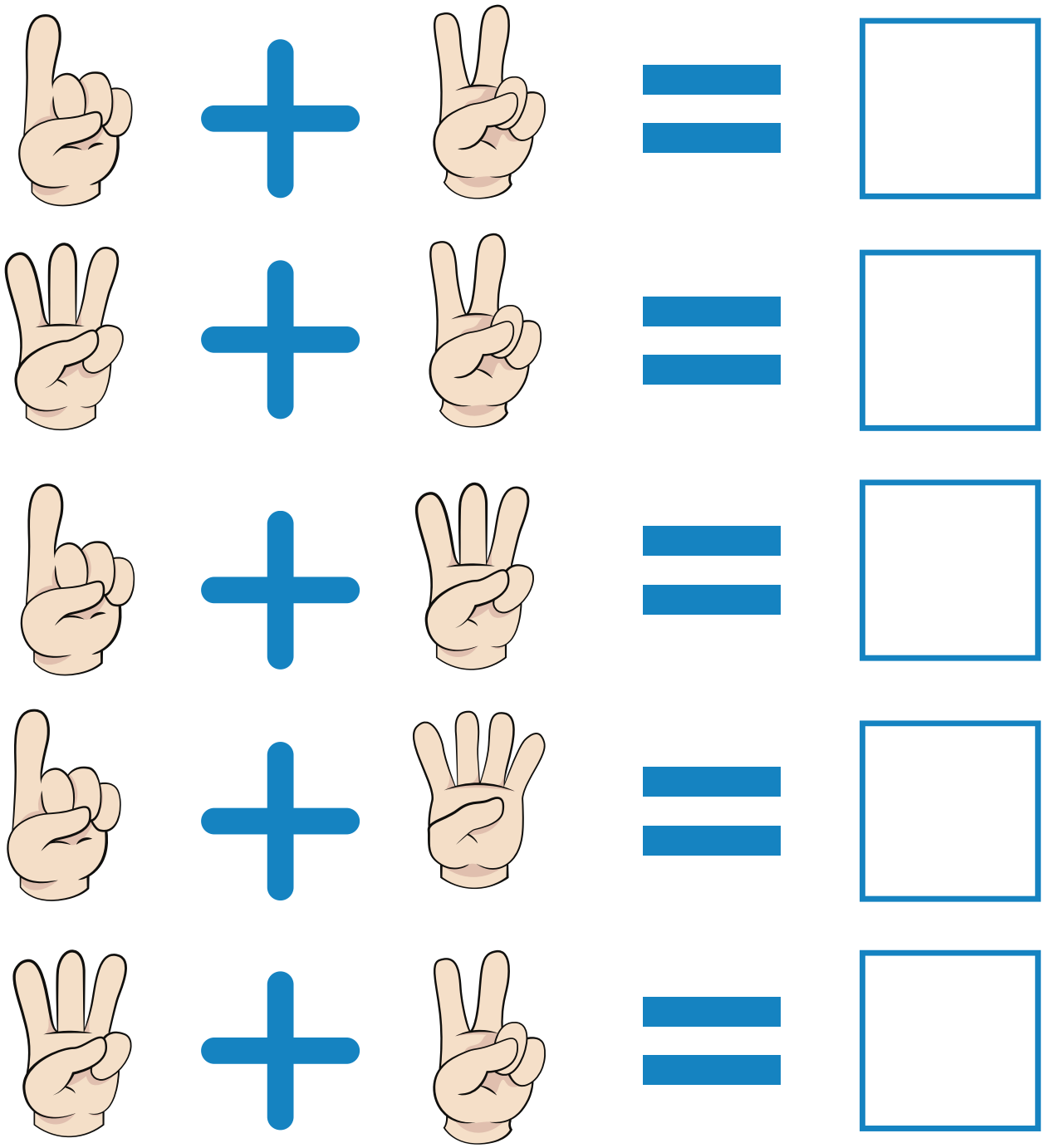

WWW.SCACA.HK

星 創 香 港 兒 童 文 化 協 會

Starla Children Arts & Culture Association

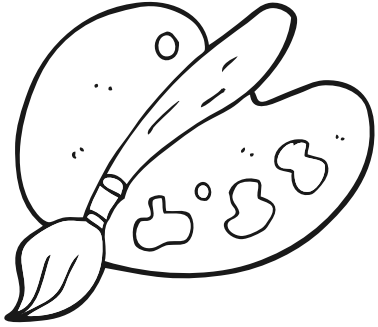

Complete the equation shown on the hands and write the answer in the space provided.

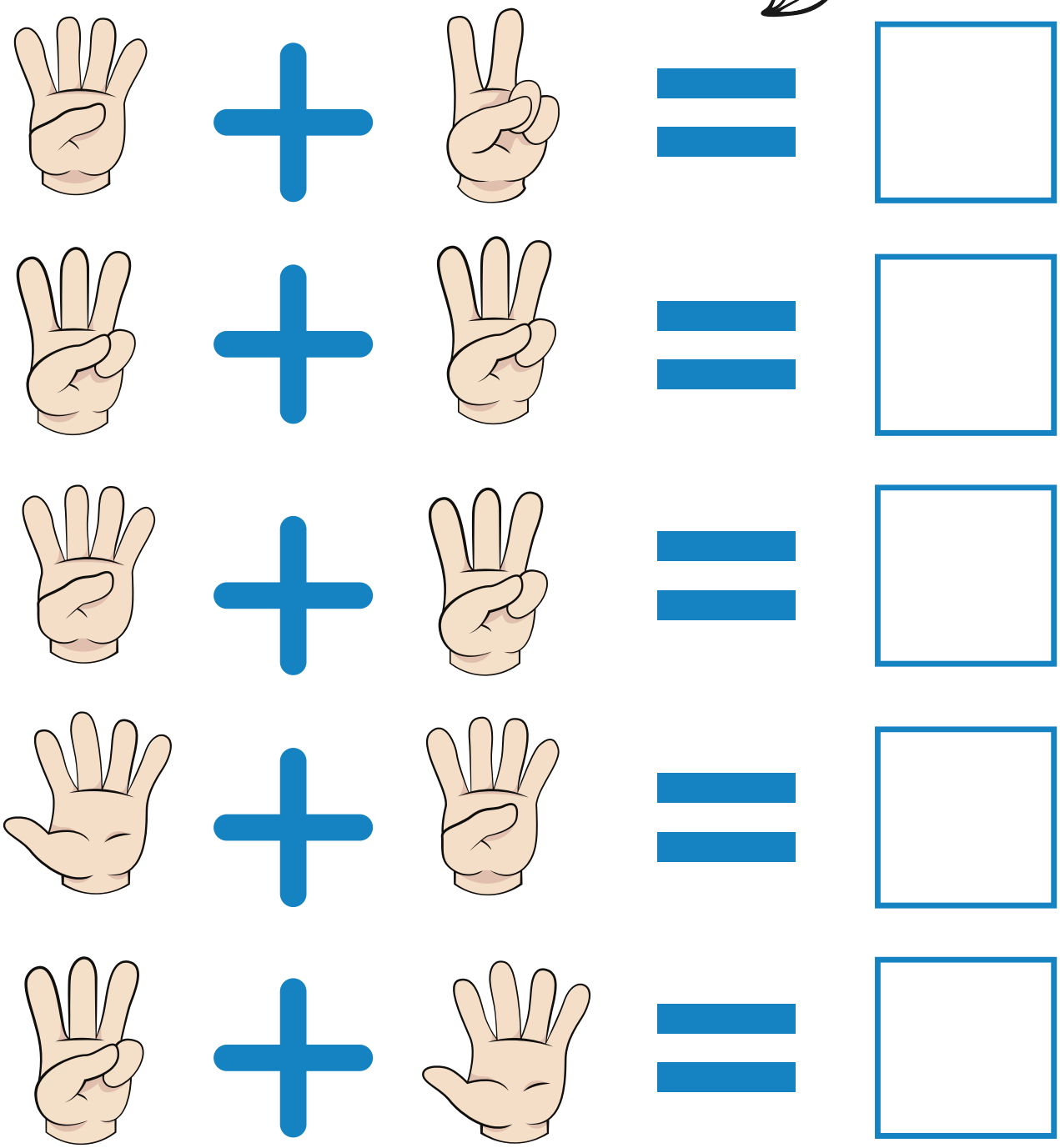

星 創 香 港 兒 童 文 化 協 會

Starla Children Arts & Culture Association

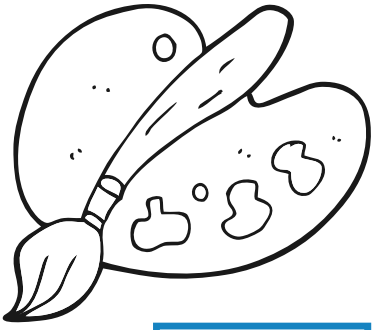

Complete the equation shown on the hands and write the answer in the space provided.

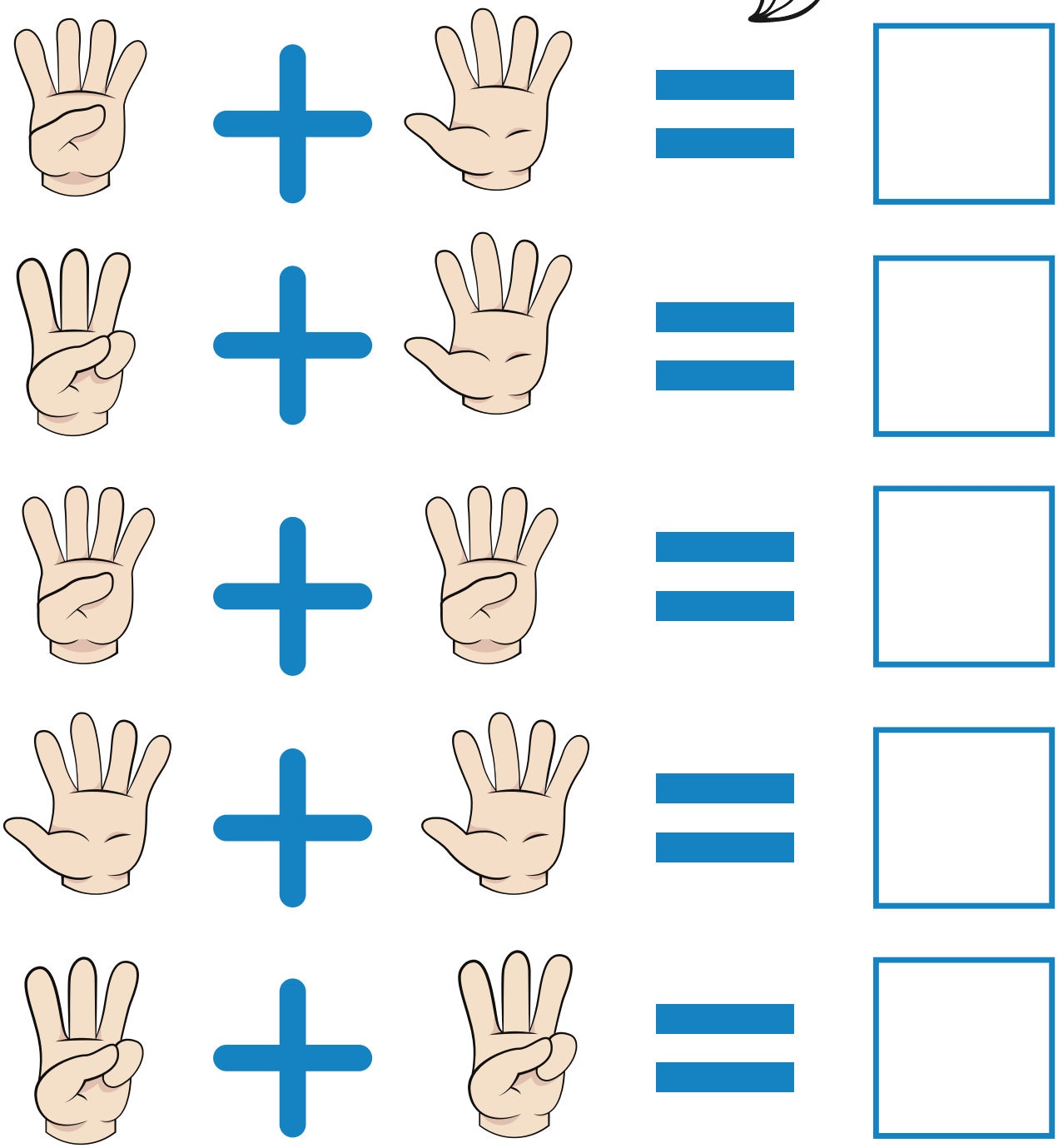